Level A

1.

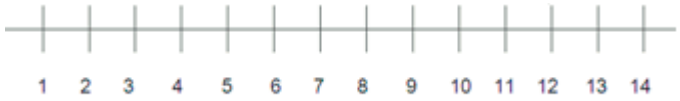

Counting on 4 from 7 is ...

A) 4
B) 3
C) 11
D) 9

2.

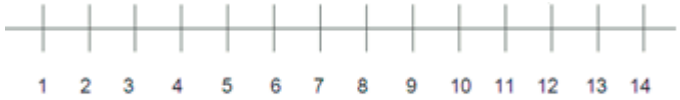

Counting back 3 from 9 is ...

A) 3
B) 6
C) 9
D) 12

3.

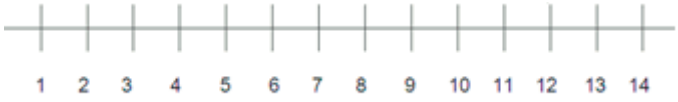

Counting on 8 from 6 is ...

A) 8
B) 10
C) 12
D) 14

4.

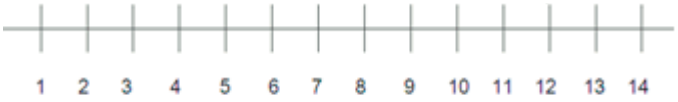

Counting back 9 from 13 is ...

A) 22
B) 9
C) 4
D) 13

5.

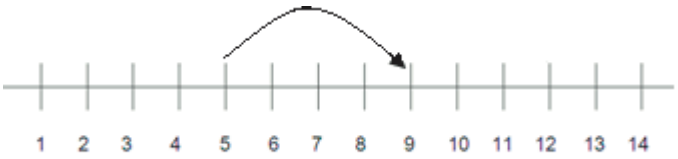

Which of the following problems does the number line show.

A) 5 + 4
B) 5 – 4
C) 9 + 5
D) 5 + 5

6.

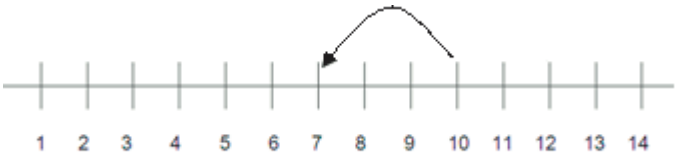

Which of the following problems does the number line show.

A) 10 + 7
B) 7 – 3
C) 10 – 3
D) 10 + 3

10.

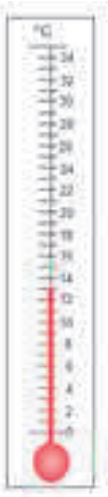

If the temperature increases by 3 degrees then it would be 16°C.

A) True
B) False

Level B

1.

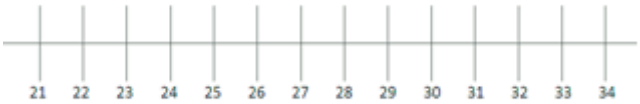

Counting on 5 from 22 is ...

A) 27
B) 17
C) 23
D) 21

2.

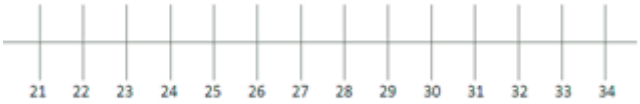

Counting back 4 from 32 is ...

A) 36
B) 28
C) 32
D) 40

3.

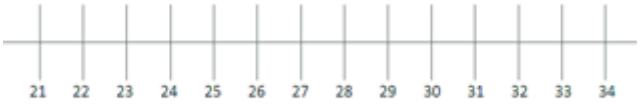

Counting on 9 from 24 is ...

A) 34
B) 33
C) 32
D) 31

4.

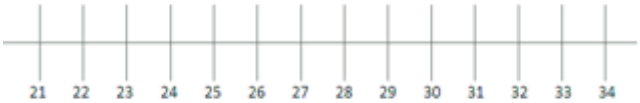

Counting back 6 from 33 is ...

A) 41
B) 34
C) 27
D) 21

5.

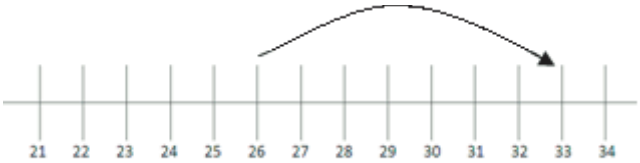

Which of the following problems does the number line show?

A) 33 + 7
B) 26 – 7
C) 26 + 7
D) 26 + 8

6.

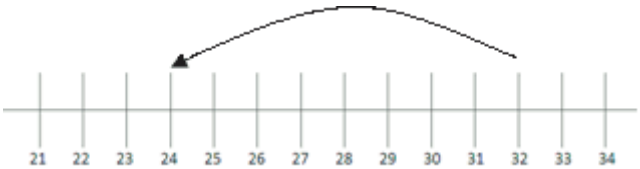

Which of the following problems does the number line show?

A) 32 + 8
B) 32 – 8
C) 24 – 8
D) 24 + 8